Exam

Name_____

MULTIPLE CHOICE. Choose the one alternative that best completes the statement or answers the question.

Solve the problem. Express your answer as an integer or simplified fraction.

1) $\frac{1}{5}(x + 15) - \frac{1}{6}(x - 6) = x - 5$ 1) _____

A) $\left\{\frac{90}{29}\right\}$ B) $\left\{\frac{30}{29}\right\}$ C) $\left\{\frac{270}{29}\right\}$ D) $\left\{\frac{210}{29}\right\}$

2) $7x - (5x - 1) = 2$ 2) _____

A) $-\frac{1}{12}$ B) $-\frac{1}{2}$ C) $\frac{1}{12}$ D) $\frac{1}{2}$

3) $\frac{x}{6} - 4 = \frac{x}{3} - 3$ 3) _____

A) 14 B) - 14 C) - 6 D) - 2

4) $-4(4x + 4) - 1 = -5(x + 1) + 3x$ 4) _____

A) $\left\{-\frac{2}{3}\right\}$ B) $\left\{\frac{4}{7}\right\}$ C) $\left\{\frac{1}{7}\right\}$ D) $\left\{-\frac{6}{7}\right\}$

5) $\frac{5x - 7}{5} = \frac{7x + 3}{2}$ 5) _____

A) $\frac{29}{45}$ B) $-\frac{29}{25}$ C) $-\frac{1}{25}$ D) $\frac{1}{45}$

6) $\frac{x}{16} - \frac{5}{8} = \frac{x + 6}{8}$ 6) _____

A) - 17 B) - 22 C) - 16 D) - 11

7) Solve: $\frac{x - 2}{3} - \frac{x - 3}{6} = \frac{3 - x}{2} - 3$ 7) _____

A) - 3 B) 3 C) - 2 D) 2

Solve the inequality and graph. Express your answer in interval notation.

8) $7x - 3 > 6x - 6$ 8) _____



A) $(-3, \infty)$

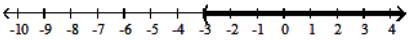


B) $(-9, \infty)$

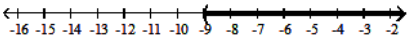


C) $[-3, \infty)$

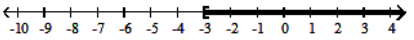


D) $(-\infty, -3]$

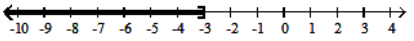


9) $-3(3x + 6) < -12x - 15$ 9) _____



A) $(-\infty, 1)$

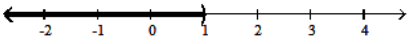


B) $[1, \infty)$

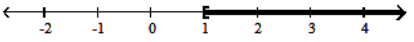


C) $(1, \infty)$

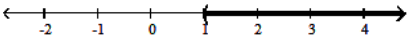


D) $(-\infty, 1]$

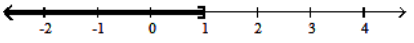

10) $18x + 3 > 3(5x - 1)$ 10) _____



A) $(-2, \infty)$

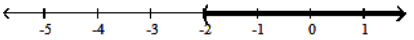


B) $(-\infty, -2]$

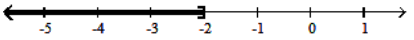


C) $(-\infty, -2)$

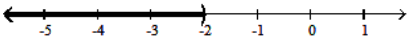


D) $[-2, \infty)$

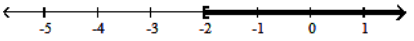


11) $-4(-2 - x) < 6x + 19 - 11 - 2x$ 11) _____



A) $(-\infty, 0)$

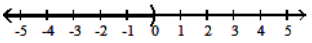


B) $\varnothing$

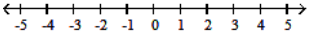


C) $(-\infty, \infty)$

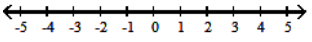


D) $(-\infty, 8)$

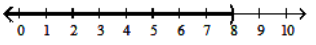

12) $-23 \le -4x - 3 \le -19$ 12) _____



A) (-5, -4)

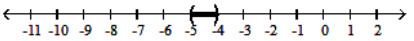


B) (4, 5)

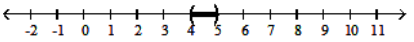


C) [4, 5]

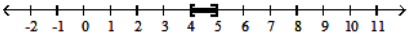


D) [-5, -4]

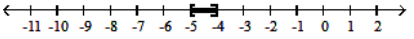


Solve the formula for the specified variable.

13) $S = 2\pi rh + 2\pi r^2$ for h 13) _____

A) $h = S - r$ B) $h = 2\pi(S - r)$ C) $h = \frac{S}{2\pi r} - 1$ D) $h = \frac{S - 2\pi r^2}{2\pi r}$

14) $7x + 10y = 19$ for y 14) _____

A) $y = 7x - 19$ B) $y = -\frac{7}{10}x + \frac{19}{10}$

C) $y = \frac{7}{10}x + \frac{19}{10}$ D) $-7x - 10y = -19$

15) $F = \frac{9}{5}C + 32$ for C 15) _____

A) $C = \frac{5}{9}(F - 32)$ B) $C = \frac{9}{5}(F - 32)$ C) $C = \frac{5}{F - 32}$ D) $C = \frac{F - 32}{9}$

16) Solve: $D = \frac{4}{5}(mx - mb)$ for m 16) _____

A) $m = \frac{4D}{5(x + b)}$ B) $m = \frac{5D}{4(x - b)}$ C) $m = \frac{4D}{5(x - b)}$ D) $m = \frac{5D}{4(x + b)}$

Solve the problem.

17) Find the Celsius temperature (to the nearest degree) when Fahrenheit temperature is 95° by solving the equation $95 = \frac{9}{5}C + 32$, where F is the Fahrenheit temperature (in degrees) and C is the Celsius temperature. 17) _____

A) 177°C B) 49°C C) 35°C D) 203°C

18) At a local grocery store the demand for ground beef is approximately 50 pounds per week when the price per pound is $4, but is only 40 pounds per week when the price rises to $5.50 per pound. Assuming a linear relationship between the demand x and the price per pound p, express the price as a function of demand. Use this model to predict the demand if the price rises to $5.80 per pound. 18) _____

A) p = 11.5x + -0.15; 40 pounds
B) p = - 0.15x + 11.5; 38 pounds
C) p = - 0.15x - 11.5; 40 pounds
D) p = 0.15x + 11.5; 38 pounds

19) Assume that the price per unit d of a certain item to the consumer is given by the equation d = 35 - .10x, where x is the number of units in demand. The price per unit from the supplier is given by the equation s = .2x + 20, where x is the number of units supplied. Find the equilibrium price and the equilibrium quantity. 19) _____

A) equilibrium price: $30 per unit; equilibrium quantity: 50 units
B) equilibrium price: $20 per unit; equilibrium quantity: 50 units
C) equilibrium price: $50 per unit; equilibrium quantity: 30 units
D) equilibrium price: $35 per unit; equilibrium quantity: 50 units

20) A piece of equipment was purchased by a company for $10,000 and is assumed to have a salvage value of $3,000 in 10 years. If its value is depreciated linearly from $10,000 to $3,000, find a linear equation in the form V = mt + b, t time in years, that will give the salvage value at any time t, $0 \le t \le 10$. 20) _____

A) T = - 700V + 10,000
B) V = - 700t + 10,000
C) V = - 700t - 10,000
D) V = 700t + 10,000

21) You have $50,000 and wish to invest part at 10% and the rest at 6%. How much should be invested at each rate to produce the same return as if it all had been invested at 9%? 21) _____

A) $37,000 at 6%, $13,000 at 10%
B) $37,000 at 10%, $13,000 at 6%
C) $37,500 at 10%, $12,500 at 6%
D) $37,500 at 6%, $12,500 at 10%

Determine whether the slope of the line is positive, negative, zero, or undefined.

22) 22) _____

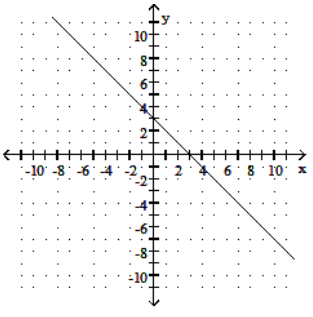


A) negative
B) undefined
C) positive
D) zero

23) 23) _____

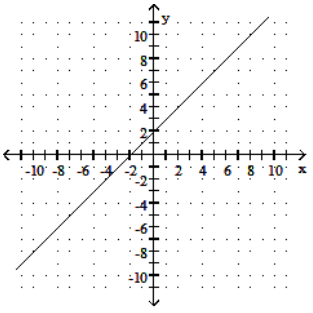


A) zero B) negative C) positive D) undefined

24) 24) _____

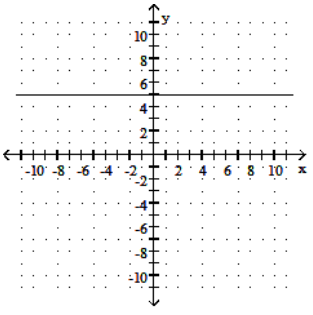


A) positive B) undefined C) negative D) zero

25) 25) _____

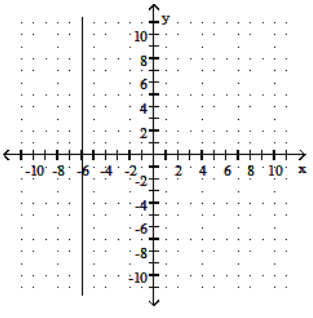


A) positive B) zero C) undefined D) negative

Graph the linear equation and determine its slope, if it exists.

26) $3x + 5y = 11$ 26) _____

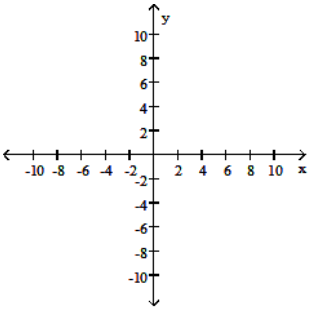

A) slope: $-\frac{3}{4}$

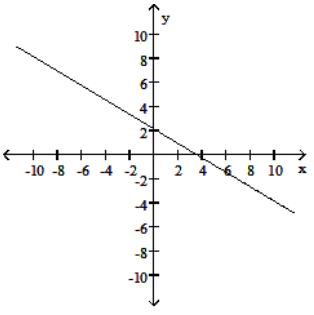

B) slope: $\frac{3}{4}$

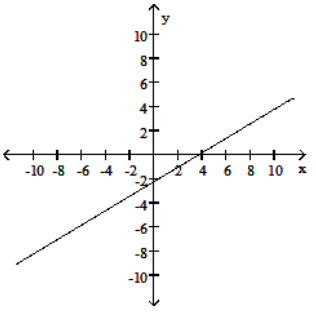

C) slope: $-\frac{3}{4}$

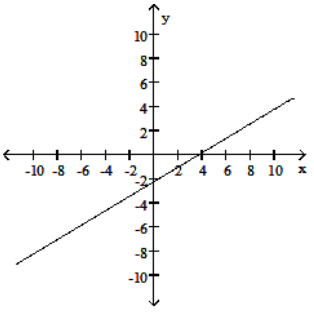

D) slope: $\frac{3}{4}$

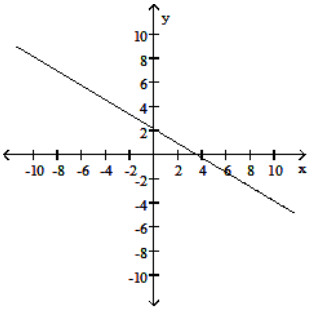

27) $2x - 5y = 20$ 27) _____

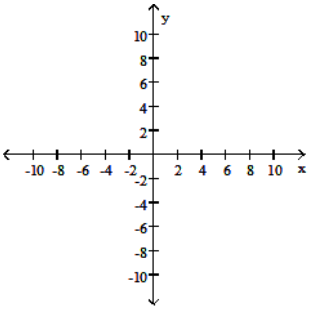

A) slope = $-\frac{2}{5}$

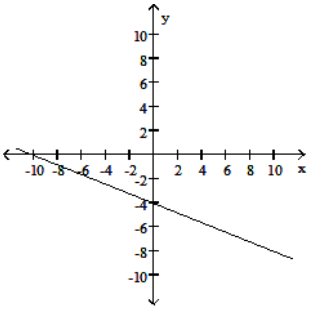

B) slope = $\frac{2}{5}$

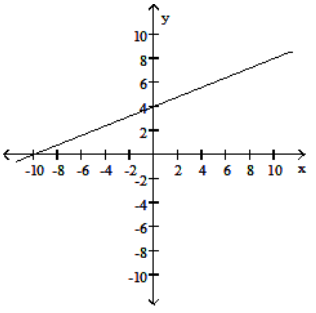

C) slope = $\frac{2}{5}$

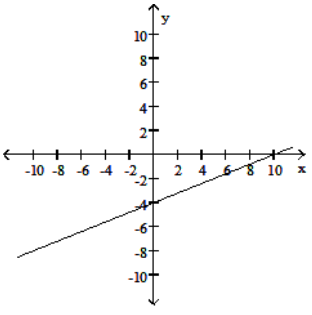

D) slope = $-\frac{2}{5}$

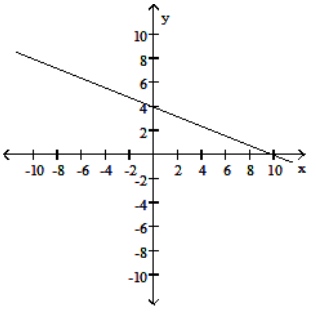

Find the slope and y intercept of the graph of the equation.

28) $y = 3x - 6$ 28) _____

A) Slope = 3, y intercept = 6

B) Slope = 6, y intercept = 3

C) Slope = -6, y intercept = 3

D) Slope = 3, y intercept = -6

29) $y = -4x + 6$ 29) _____

A) Slope = 6, y intercept = -4
B) Slope = -6, y intercept = -4
C) Slope = 4, y intercept = -6
D) Slope = -4, y intercept = 6

30) $y = \frac{5}{2}x - \frac{7}{2}$ 30) _____

A) Slope = $\frac{5}{2}$; y intercept = $\frac{7}{2}$
B) Slope = $\frac{7}{2}$; y intercept = $\frac{5}{2}$
C) Slope = $-\frac{7}{2}$; y intercept = $\frac{5}{2}$
D) Slope = $\frac{5}{2}$; y intercept = $-\frac{7}{2}$

31) $y = -\frac{4}{5}x + \frac{32}{5}$ 31) _____

A) Slope = $\frac{4}{5}$; y intercept = $\frac{32}{5}$
B) Slope = $-\frac{4}{5}$; y intercept = $\frac{32}{5}$
C) Slope = $\frac{4}{5}$; y intercept = $\frac{22}{5}$
D) Slope = $\frac{5}{4}$; y intercept = $\frac{22}{5}$

32) $y = -\frac{x}{2} + 3$ 32) _____

A) Slope = $-\frac{1}{2}$; y intercept = -3
B) Slope = 3; y intercept = $-\frac{1}{2}$
C) Slope = $-\frac{1}{2}$; y intercept = 3
D) Slope = 3; y intercept = $\frac{1}{2}$

33) $y = x - 5$ 33) _____

A) Slope = -5; y intercept = -1
B) Slope = 0; y intercept = 5
C) Slope = 1; y intercept = -5
D) Slope = -5; y intercept = 1

Write an equation of the line with the indicated slope and y intercept.

34) Slope = 4, y intercept = -5 34) _____

A) $y = -4x - 5$
B) $y = 4x - 5$
C) $y = 5x + 4$
D) $y = 5x - 4$

35) Slope = -4, y intercept = 6 35) _____

A) $y = -4x - 6$
B) $y = -4x + 6$
C) $y = 4x + 6$
D) $y = 6x - 4$

36) Slope = $\frac{5}{2}$; y intercept = $-\frac{3}{2}$ 36) _____

A) $y = -\frac{3}{2}x + \frac{5}{2}$
B) $y = \frac{5}{2}x - \frac{3}{2}$
C) $y = \frac{5}{2}x + \frac{3}{2}$
D) $y = \frac{3}{2}x - \frac{5}{2}$

37) Slope = $-\frac{3}{4}$; y intercept = $\frac{21}{4}$ 37) _____

A) $y = -\frac{4}{3}x + \frac{21}{4}$
B) $y = -\frac{3}{4}x + \frac{21}{4}$
C) $y = -\frac{3}{4}x - \frac{21}{4}$
D) $y = \frac{3}{4}x + \frac{13}{4}$

38) Slope = $-\frac{1}{2}$; y intercept = -2 38) _____

A) $y = -2x + \frac{1}{2}$ B) $y = \frac{x}{2} - 2$ C) $y = -2x - \frac{1}{2}$ D) $y = -\frac{x}{2} - 2$

39) Slope = 1; y intercept = 1 39) _____

A) y = 1x - 1 B) y = x + 1 C) y = -x + 1 D) y = 1x + 1

Provide an appropriate response.

40)

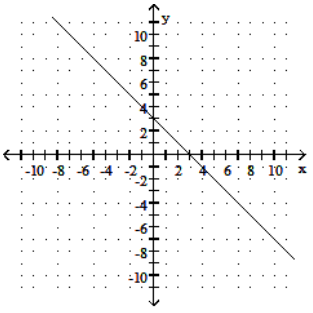

Use the graph to find the slope-intercept form of the equation of the line. 40) _____

A) y = x + 3 B) y = x - 3 C) y = -x + 3 D) y = 3x

41)

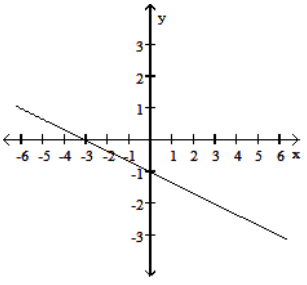

Write the equation of the line in the following graph. 41) _____

A) $f(x) = -\frac{1}{3}x + 1$ B) $f(x) = -\frac{1}{3}x - 1$ C) $f(x) = \frac{1}{3}x - 1$ D) $f(x) = \frac{1}{3}x + 1$

42) Find the slope of the line 3x + 4y = 11. 42) _____

A) $-\frac{3}{4}$ B) $\frac{3}{4}$ C) 0 D) $-\frac{4}{3}$

43)

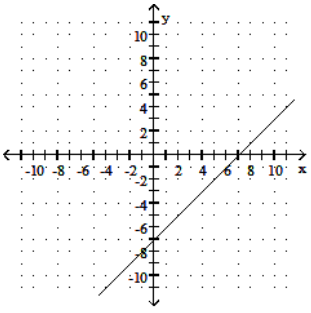

Use the graph to find the slope, x-intercept and y-intercept of the line. 43) _____

A) slope = -1
x-intercept = (7, 0)
y-intercept = (0, -7)

B) slope = - 1
x-intercept = (-7, 0)
y-intercept = (0, 7)

C) slope = 1
x-intercept = (0, 7)
y-intercept = (-7, 0)

D) slope = 1
x-intercept = (7, 0)
y-intercept = (0, -7)

44) Graph the linear function defined by $f(x) = \frac{2}{3}x + 2$ and indicate the slope and intercepts. 44) _____

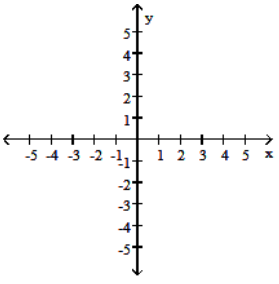


A) x-intercept = 2; y-intercept = -3; slope $\frac{2}{3}$

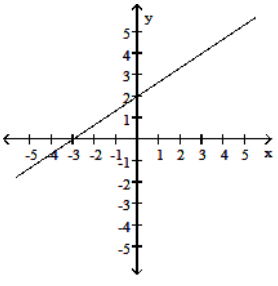


B) x-intercept = -2; y-intercept = 3; slope $\frac{2}{3}$

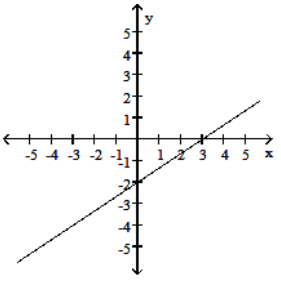

C) x-intercept = -3; y-intercept = 2; slope $\frac{2}{3}$

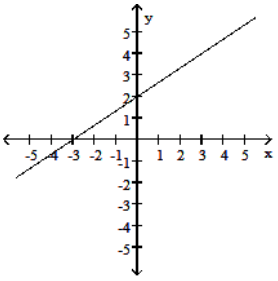


D) x-intercept = 3; y-intercept = -2; slope $\frac{2}{3}$

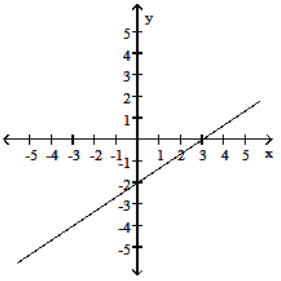

Graph the equation.

45) $72 + 8y = 0$ 45) _____

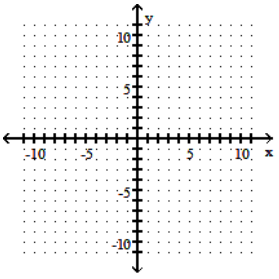


A)

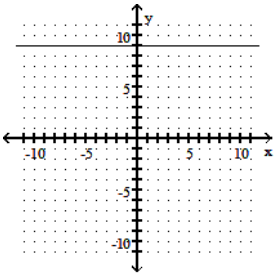


B)

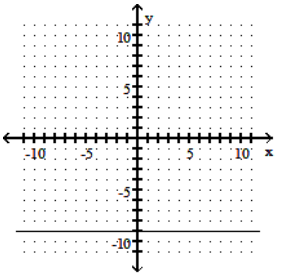


C)

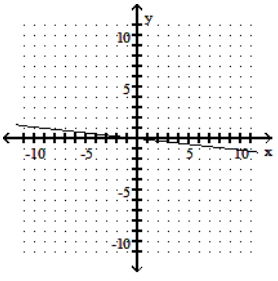


D)

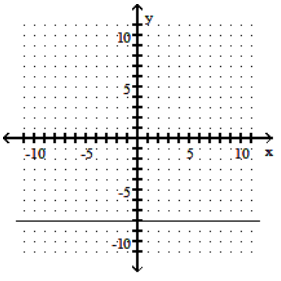


Provide an appropriate response.

46) Find the line passing through the two points. Write the equation in standard form. 46) _____
(10, 9) and (10, 1)

A) $x = 10$ B) $x + y = 11$ C) $x + y = 19$ D) $y = 9$

47) Find the line passing through the two points. Write the equation in standard form. 47) _____
(-3, 6) and (6, 6)

A) $y = 6$ B) $-2x - y\ 0$ C) $-x - 2y = 0$ D) $x = -2$

Write the slope-intercept equation ($y = mx + b$) for a line with the given characteristics.

48) $m = -4$, y-intercept $(0, -7)$ 48) _____

A) $y = -4x$ B) $y = -4x - 7$ C) $4x + y = -7$ D) $y = -7x - 4$

49) $m = 3$, passing through $(1, -2)$ 49) _____

A) $y = 3x - 5$ B) $y = 5x - 3$ C) $y = 3x$ D) $y - 5 = 3x$

Provide an appropriate response.

50) Find the standard form of the equation of the line with slope of $-\frac{2}{7}$ and passing through $(4, 4)$. 50) _____

A) $7x + 2y = -36$ B) $2x + 7y = -36$ C) $2x - 7y = 36$ D) $2x + 7y = 36$

Find the slope of the line containing the given points.

51) $(9, -7)$; $(-6, 6)$ 51) _____

A) $\frac{15}{13}$ B) $-\frac{15}{13}$ C) $-\frac{13}{15}$ D) $\frac{13}{15}$

52) $(6, 1)$ and $(6, -4)$ 52) _____

A) 0 B) $-\frac{1}{4}$ C) $-4$ D) Undefined

53) $(-5, 2)$ and $(0, 2)$ 53) _____

A) $-\frac{5}{2}$ B) 0 C) $\frac{5}{2}$ D) Undefined

Provide an appropriate response.

54) Find the standard form of the equation of the line passing through the two points. 54) _____
$(2, -6)$ and $(-9, 6)$

A) $-8x + 15y = -18$ B) $8x - 15y = -18$
C) $-12x + 11y = -42$ D) $12x + 11y = -42$

55) Write the equation of a line that passes through $(3, 9)$ and $(0, -7)$. Write the final answer in the form $Ax + By = C$ where A, B, and C are integers with no common divisors (other than $\pm 1$) and $A > 0$. 55) _____

A) $16x - 3y = 21$ B) $16x - 3y = -21$ C) $-16x + 3y = 21$ D) $3x - 16y = 21$

56) Write the equation of a line that passes through $(-1, 4)$ and $(5, -1)$. Write the final answer in the form $Ax + By = C$ where A, B, and C are integers with no common divisors (other than $\pm 1$) and $A > 0$. 56) _____

A) $5x - 6y = 19$ B) $5x + 6y = -19$ C) $-5x + 6y = 19$ D) $5x + 6y = 19$

Solve the problem.

57) The cost of manufacturing a computer part is related to the quantity produced, x, during a production run. When 100 parts are produced, the cost is \$300. When 600 parts are produced, the cost is \$4800. Find an equation of the line relating quantity produced to cost. Write the final answer in the form $C = mx + b$. 57) _____

A) $C = 9x - 600$ B) $C = 600x + 9$ C) $C = 9x$ D) $C = 9x + 600$

58) The cost for labor associated with fixing a washing machine is computed as follows: There is a fixed charge of $25 for the repairman to come to the house, to which a charge of $20 per hour is added. Find an equation that can be used to determine the labor cost, C, of a repair that takes x hours. Write the final answer in the form C = mx + b. 58) _____

A) C = -20x + 25 B) C = 25x + 20 C) C = 45x D) C = 20x + 25

59) A small company that makes hand-sewn leather shoes has fixed costs of $320 a day, and total costs of $1200 per day at an output of 20 pairs of shoes per day. Assume that total cost C is linearly related to output x. Find an equation of the line relating output to cost. Write the final answer in the form C = mx + b. 59) _____

A) C = 44x + 1520 B) C = 44x + 320 C) C = 60x + 1520 D) C = 60x + 320

60) Using a phone card to make a long distance call costs a flat fee of $0.85 plus per $0.19 minute starting with the first minute. Find the total cost of a phone call which lasts 8 minutes. 60) _____

A) $1.52 B) $8.16 C) $6.00 D) $2.37

61) The mathematical model C = 600 x + 30,000 represents the cost in dollars a company has in manufacturing x items during a month. Using this model, how much does it cost to produce 600 items? 61) _____

A) $50.00 B) $0.08 C) $390,000 D) $360,000

Use the graph to find the average rate of change.

62) 62) _____

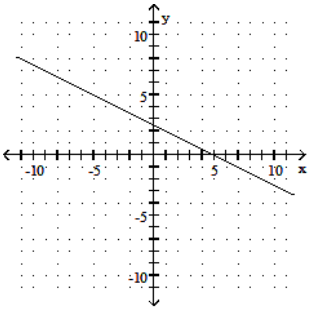


A) - 2 B) $\frac{1}{2}$ C) 2 D) $-\frac{1}{2}$

63) 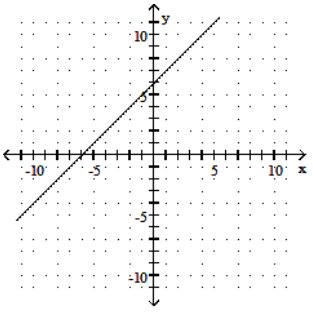


63) _____

A) -1 B) 6 C) 1 D) -6

Provide an appropriate response.

64) Given two points $(x_1, y_1)$ and $(x_2, y_2)$, the ratio of the change in y to the change in x is called. 64) _____

A) x-intercept
B) slope
C) equilibrium point
D) break-even point

Use the REGRESSION feature on a graphing calculator.

65) The paired data below consists of the temperature on randomly chosen days and the amount of a certain kind of plant grew (in millimeters). 65) _____

| Temp, x | 62 | 76 | 50 | 51 | 71 | 46 | 51 | 44 | 79 |
|---|---|---|---|---|---|---|---|---|---|
| Growth, y | 36 | 39 | 50 | 13 | 33 | 33 | 17 | 6 | 16 |

Find the linear function that predicts a plant's growth as a function of the temperature. Round your answer to two decimal places.

A) $y = -0.06x^2 + 7.20x - 191.23$
B) $y = 14..57x + 0.21$
C) $y = -9.19x^3 + 0.11x^2 - 2.90x + 6.54$
D) $y = 0.21x + 14.57$

66) The use of bottled water in the United States has shown a steady increase in recent years. The table shows the annual per capita consumption for the years 1995 - 2001. 66) _____

| Year | 1995 | 1996 | 1997 | 1998 | 1999 | 2000 | 2001 |
|---|---|---|---|---|---|---|---|
| Gallons/person | 4.4 | 5.1 | 5.7 | 6.4 | 7.3 | 8.0 | 10.2 |

With x being the years since 1995, find the linear function that represents this data. Round your answer to two decimal places.

A) $y = 0.1x^2 + 0.29x + 4.57$
B) $y = 0.04x^3 - 0.23x^2 + 1.01x + 4.35$
C) $y = 0.89x + 4.07$
D) $y = 4.07x + 0.89$

67) A study was conducted to compare the average time spent in the lab each week versus course grade for computer students. The results are recorded in the table below. 67) _____

| Hours in lab | 10 | 11 | 16 | 9 | 7 | 15 | 16 | 10 |
|---|---|---|---|---|---|---|---|---|
| Grade (percent) | 96 | 51 | 62 | 58 | 89 | 81 | 46 | 51 |

Use linear regression to find a linear function that predicts a student's course grade as a function of the number of hours spent in lab.

A) y = 1.86 + 88.6x
B) y = 0.930 + 44.3x
C) y = 88.6 - 1.86x
D) y = 44.3 + 0.930x

68) In the table below, x represents the number of years since 2000 and y represents sales (in thousands of dollars) of a clothing company. Use the regression equation to estimate sales in the year 2006. Round to the nearest thousand dollars. 68) _____

| Year x | 1 | 2 | 3 | 4 | 5 |
|---|---|---|---|---|---|
| Sales y | 84 | 76 | 39 | 30 | 26 |

A) $2,000
B) $14,000
C) $20,000
D) $8,000

69) For some reason the quality of production decreased as the year progressed at a flash drive manufacturing plant. The following data represent the percentage of defective flash drives produced at the plant in the corresponding month of the year. 69) _____

| Month, x | 2 | 3 | 5 | 7 | 8 | 9 | 12 |
|---|---|---|---|---|---|---|---|
| % defective, y | 1.3 | 1.6 | 2.0 | 2.4 | 2.6 | 2.8 | 3.1 |

Use the regression equation with values rounded to four decimals to predict the percentage of defective drives in month 6, June.

A) 2.0%
B) 2.3%
C) 2.15%
D) 2.20%

70) Efficiency experts rate employees according to job performance and attitude. The results for several randomly selected employees are given below. 70) _____

| Attitude, x | 59 | 63 | 65 | 69 | 58 | 77 | 76 | 69 | 70 | 64 |
|---|---|---|---|---|---|---|---|---|---|---|
| Performance, y | 72 | 67 | 78 | 82 | 75 | 87 | 92 | 83 | 87 | 78 |

Find the regression line which can be used to predict performance rating if attitude rating is known.

A) y = 92.3 - 0.669x
B) y = 2.81 + 1.35x
C) y = 11.7 + 1.02x
D) y = -47.3 + 2.02x

Solve the problem.

71) Suppose the sales of a particular brand of MP3 player satisfy the relationship S = 200x + 3800, where S represents the number of sales in year x, with x = 0 corresponding to 2002 . Find the number of sales in 2005. 71) _____

A) 12,600
B) 6400
C) 4200
D) 4400

Answer Key
Testname: UNTITLED1

1) C
2) D
3) C
4) D
5) B
6) B
7) C
8) A
9) A
10) A
11) B
12) C
13) D
14) B
15) A
16) B
17) C
18) B
19) A
20) B
21) C
22) A
23) C
24) D
25) C
26) A
27) C
28) D
29) D
30) D
31) B
32) C
33) C
34) B
35) B
36) B
37) B
38) D
39) B
40) C
41) B
42) A
43) D
44) C
45) B
46) A
47) A
48) B
49) A
50) D

Answer Key
Testname: UNTITLED1

51) C
52) D
53) B
54) D
55) A
56) D
57) A
58) D
59) B
60) D
61) C
62) D
63) C
64) B
65) D
66) C
67) C
68) A
69) C
70) C
71) D